Name Date

ODD AND EVEN NUMBERS USING MODELS 5

- *For each question, write down the number of objects and highlight whether the number is even or odd.*

1) 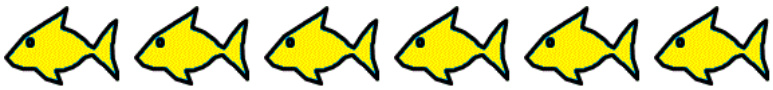

6 fish.
This number is
even / odd.

2) 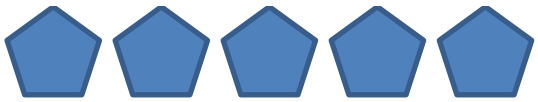

____ pentagons.
This number is
even / odd.

3) 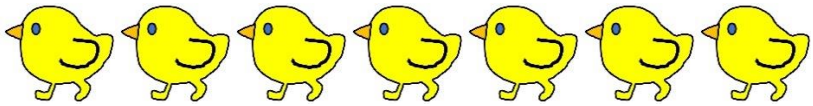

____ chicks.
This number is
even / odd.

4) 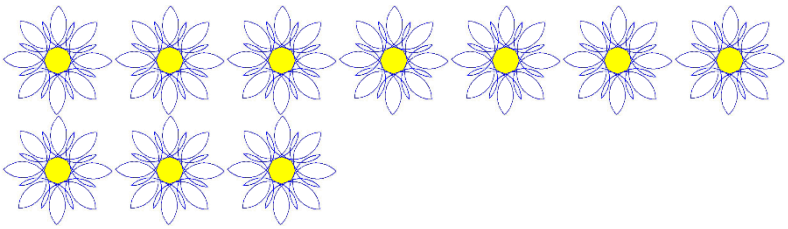

____ flowers.
This number is
even / odd.

5) 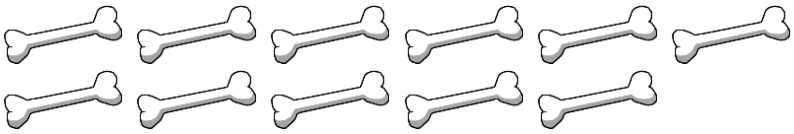

____ bones.
This number is
even / odd.

6) 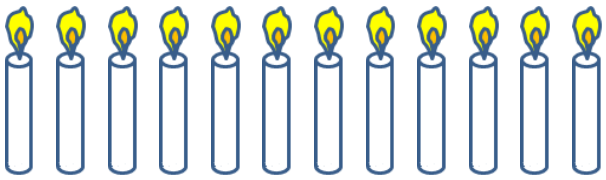

____ candles.
This number is
even / odd.

Name Date

ODD AND EVEN NUMBERS USING MODELS 5 ANSWERS

1) 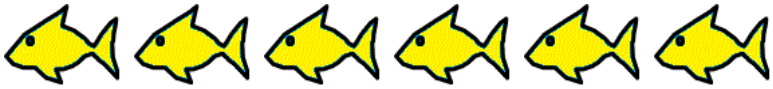

6 fish.
This number is
even / odd.

2) 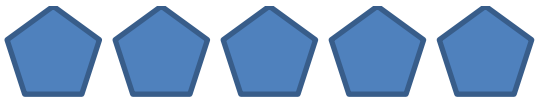

5 pentagons.
This number is
even / **odd**.

3) 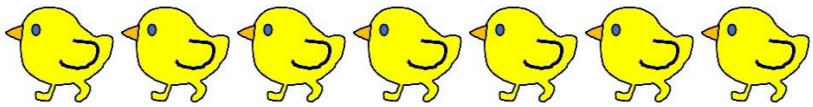

7 chicks.
This number is
even / **odd**.

4) 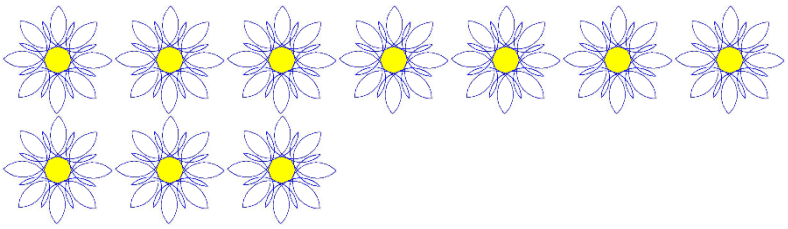

10 flowers.
This number is
even / odd.

5) 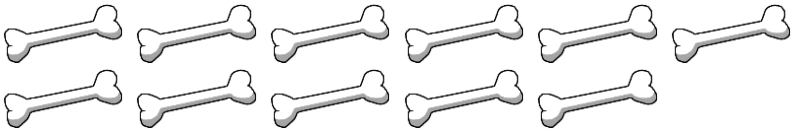

11 bones.
This number is
even / **odd**.

6) 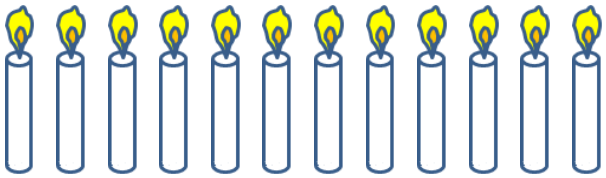

12 candles.
This number is
even / odd.